1 Schrijf de best passende naam onder de ruimtefiguren.

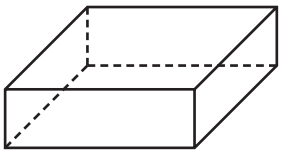	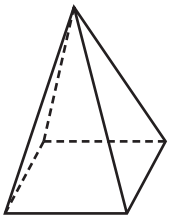	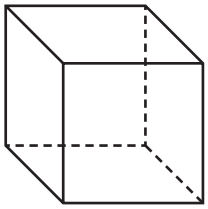	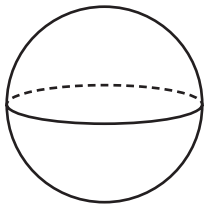
balk	piramide	kubus	bol
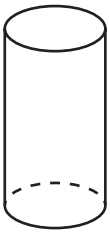		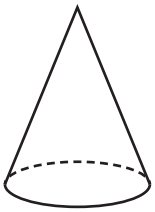	
cilinder		kegel	

2 Het dagelijks leven: noteer de best passende wiskundige naam onder de ruimtefiguren.

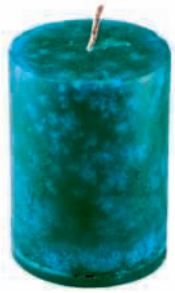	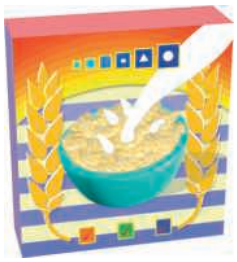	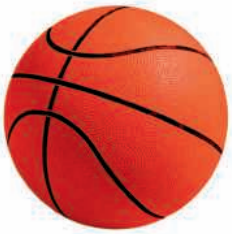	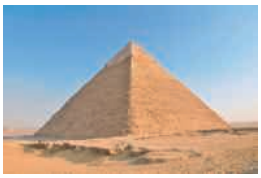	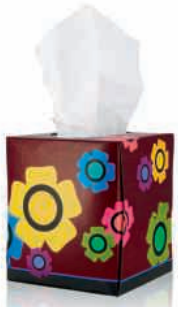
cilinder	balk	bol	piramide	kubus

3 Welke ruimtefiguren worden hier weergegeven? Noteer in de tabel.

vooraanzicht	bovenaanzicht	zijaanzicht	naam
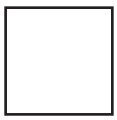	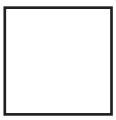	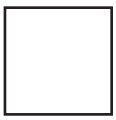	kubus
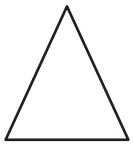	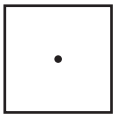	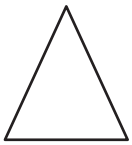	piramide